Grade 4 - Assessment – How Heavy? How Light?

1. Tick ✓ all the correct pictures

A.

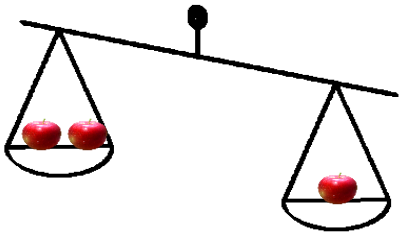

B

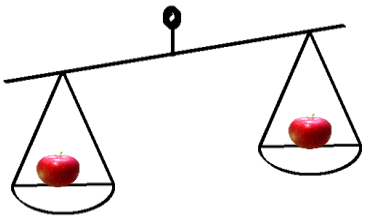

C.

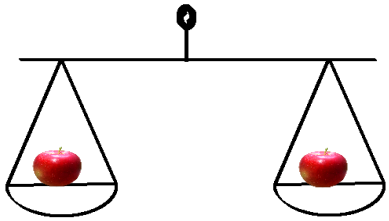

D

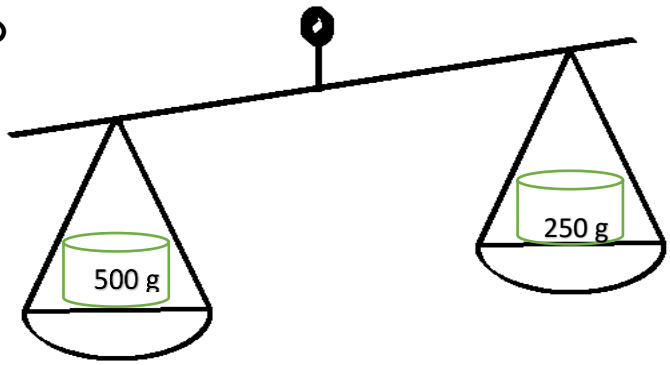

2.

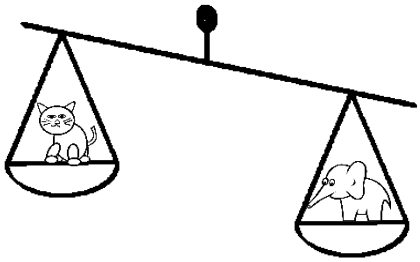

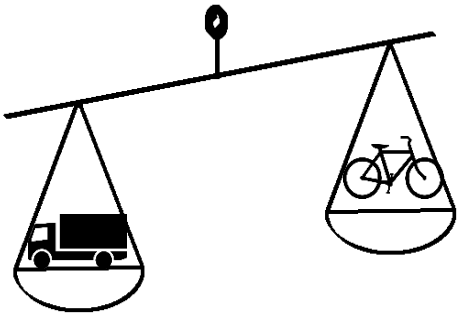

An elephant is **heavier** than a cat.

An elephant weighs **more** than a cat.

A cat weighs **less** than an elephant.

A lorry weighs _____than a cycle.

A lorry is _____than a cycle.

A cycle weighs_____ than a lorry.

3.Match the following:

a.

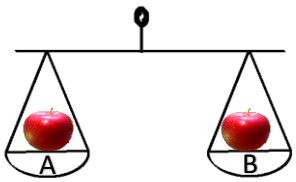

Weight in A is **more** than weight in B

b.

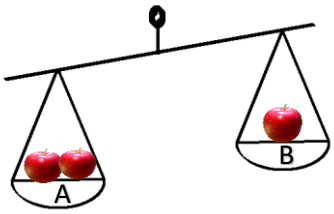

weight in A is **less** than weight in B

c.

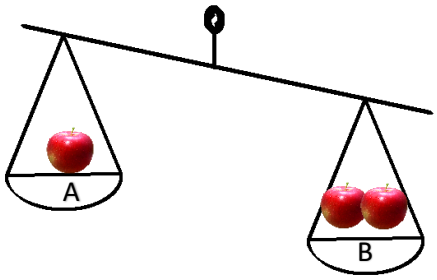

Weight in A is **equal** to weight in B

4.

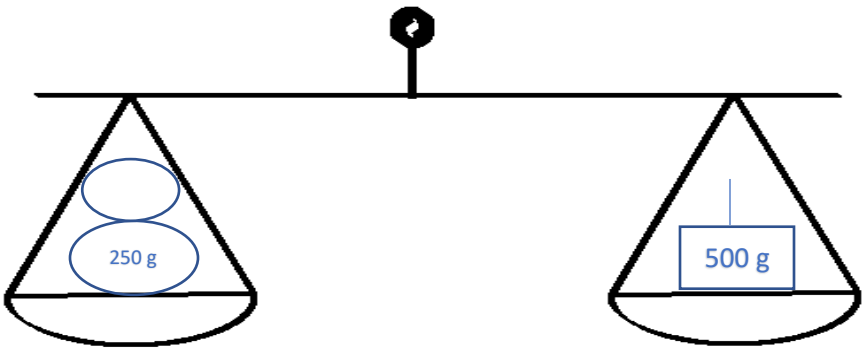

Write the correct weights in the blank place

5.

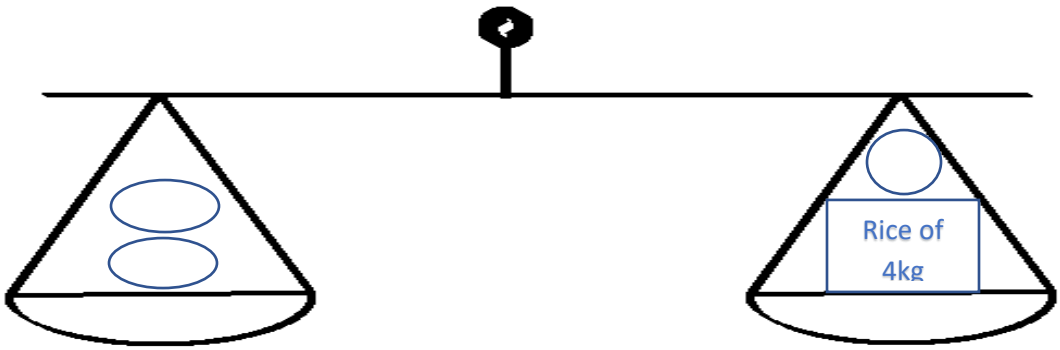

Rahul has weights of 1 kg, 2 kg and 3 kg. He wants to weigh 4 kg of rice. Fill the weights in empty boxes given below.

6. Weight of 1 orange is 100 g. Weight of 1 apple is 250 g. Which weighs more? Draw the weighing balance placing one orange and one apple on it.