Objects	Sharing	Numbers	Division
If there are six bananas 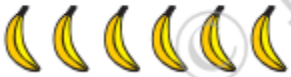	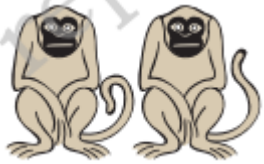 and two monkeys,	6 bananas shared among 2 monkeys	6÷2 = 3
Share the Grains 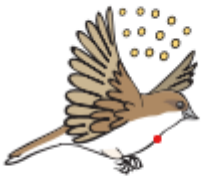 Mummy bird brings 12 grains. How to distribute equally?	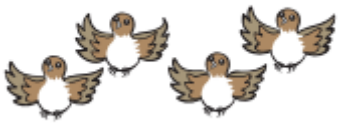		
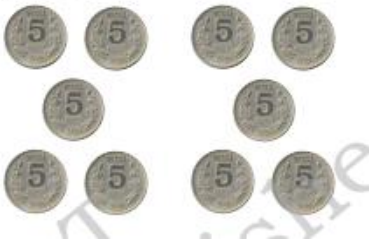 5 friends found 10 five-rupee coins. How to share them equally?	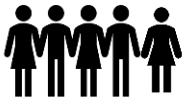		